Describe turns

Complete the sentences to describe the turns made.

Shape	Shape after turn	Turn made
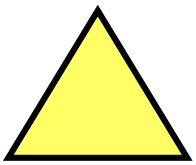	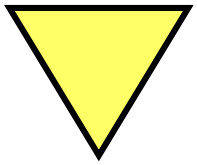	The shape has turned a _____ turn.
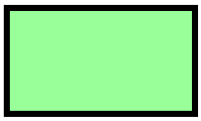	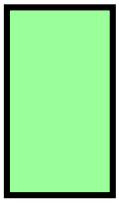	The shape has turned a _____ turn.
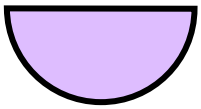	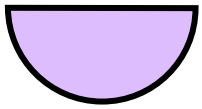	The shape has turned a _____ turn.
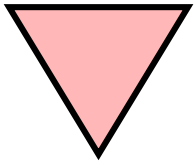	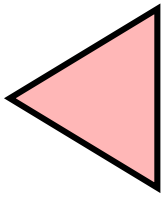	The shape has turned a _____ turn.
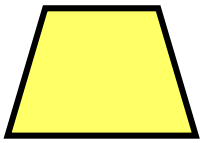	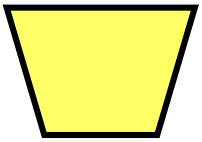	The shape has turned a _____ turn.
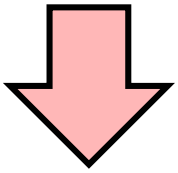	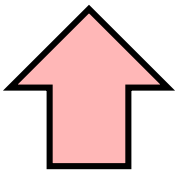	The shape has turned a _____ turn.
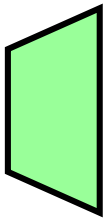	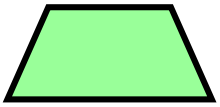	The shape has turned a _____ turn.

© Primary Stars Education

Describe turns

Complete the table by creating your own turns.

Shape	Shape after turn	Turn made
		The shape has turned a _____ turn.
		The shape has turned a _____ turn.
		The shape has turned a _____ turn.
		The shape has turned a _____ turn.
		The shape has turned a _____ turn.
		The shape has turned a _____ turn.
		The shape has turned a _____ turn.

© Primary Stars Education

Describe turns

Complete the sentences to describe the turns made.

Shape	Shape after turn	Turn made
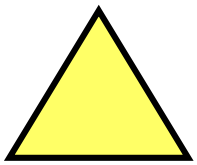	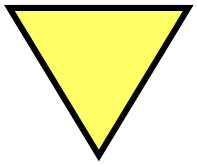	
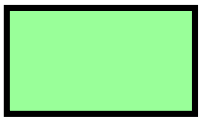	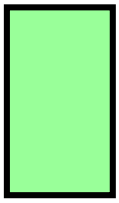	
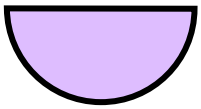	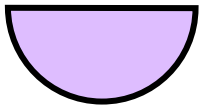	
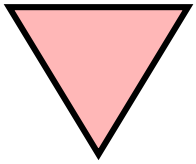	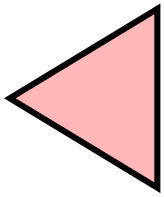	
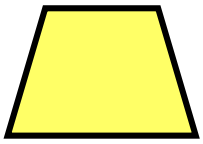	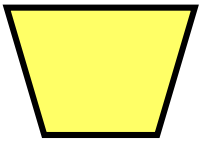	
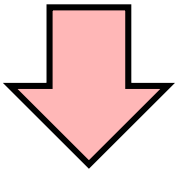	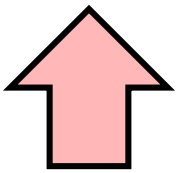	
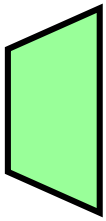	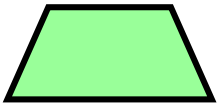	

© Primary Stars Education

Describe turns

Complete the table by creating your own turns.

Shape	Shape after turn	Turn made

© Primary Stars Education

Answers - Describe turns

Complete the sentences to describe the turns made.

Shape	Shape after turn	Turn made
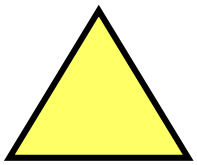	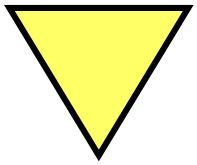	The shape has turned a half turn.
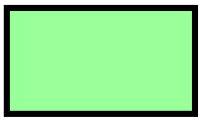	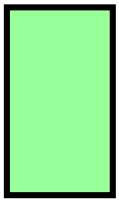	The shape has turned a quarter / three-quarter turn.
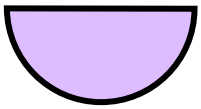	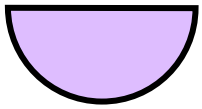	The shape has turned a full turn.
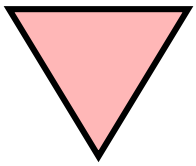	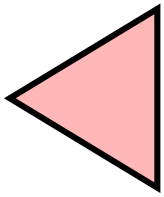	The shape has turned a quarter / three-quarter turn.
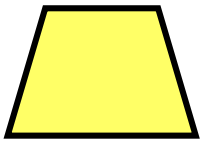	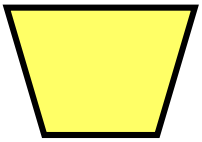	The shape has turned a half turn.
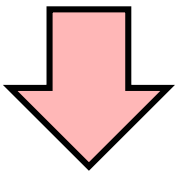	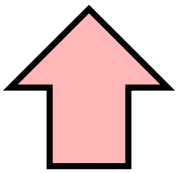	The shape has turned a half turn.
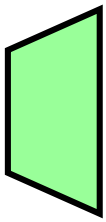	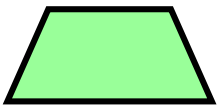	The shape has turned a quarter / three-quarter turn.

© Primary Stars Education